1 Which group shows 4 animals?

6 - 2 = 4

a) 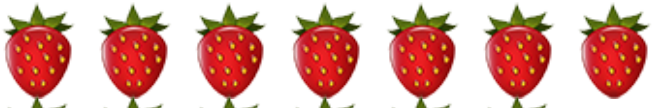

b) 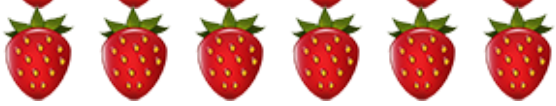

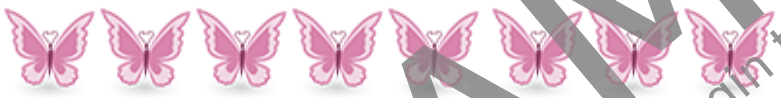

2 Subtract:

8 - 3 = _____

3 Subtract:

6 - 3 = _____

4 Which group shows 2 animals?

4 - 2 = 2

a) 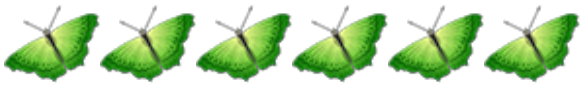

b) 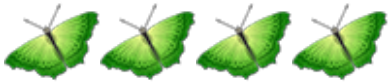

SAMPLE
Please register/login to get full pdf access

Copyright © 2015 MathPlaza.com

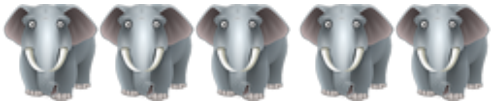

5 Subtract:

5 - 2 = _____

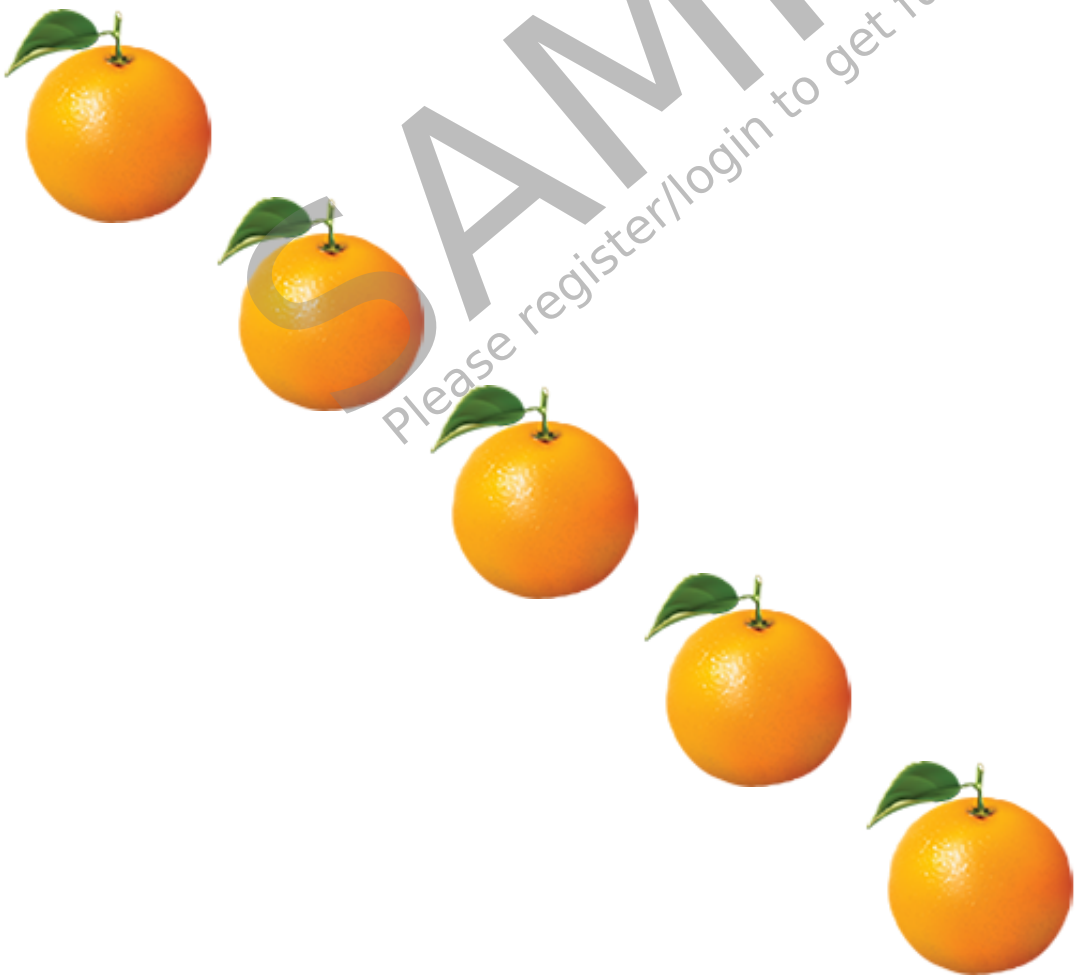

6 Subtract:

5 - 1 = _____

SAMPLE
Please register/login to get full pdf access

Copyright © 2015 MathPlaza.com

7 Subtract:

5 - 1 = _____

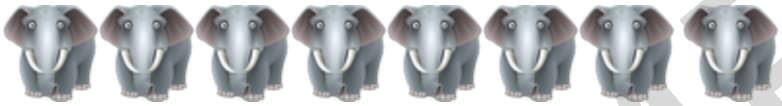

8 Subtract:

8 - 1 = _____

SAMPLE
Please register/login to get full pdf access

Copyright © 2015 MathPlaza.com