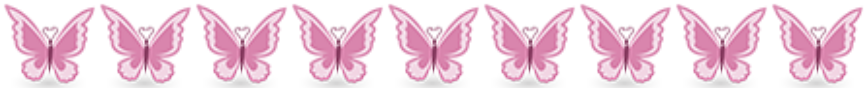

1 How many butterflies are there?

_____

2 Which picture shows 37 strawberries?

a)

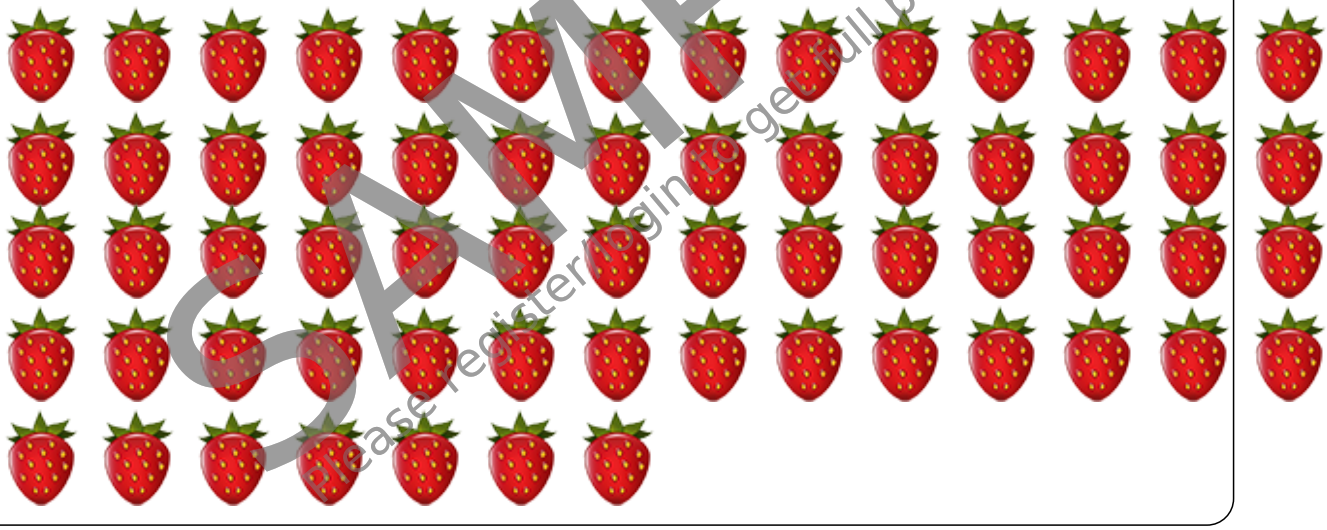

b)

3 Counting **up** from 20 which number comes next?

_____

SAMPLE
Please register/login to get full pdf access

Copyright © 2015 MathPlaza.com

4 How do you write this number using digits?

three

a) 4 b) 3 c) 2

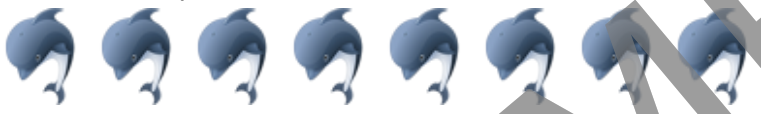

5 Count the dolphin.

Now count down by 1. Choose the picture where 1 dolphin is missing.

a)

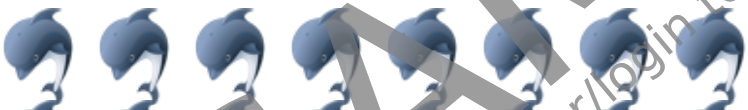

b)

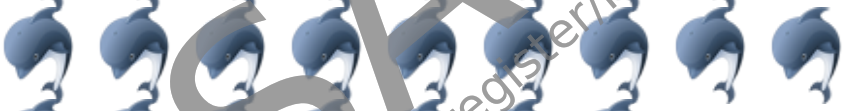

c)

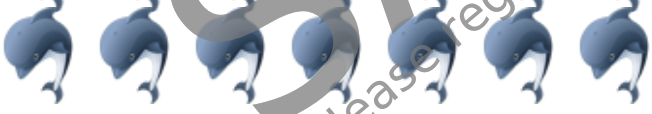

SAMPLE
Please register/login to get full pdf access

6 Counting **up** from 14 which number comes next?

_____

7 Counting **up** from 4 which number comes next?

_____

Copyright © 2015 MathPlaza.com

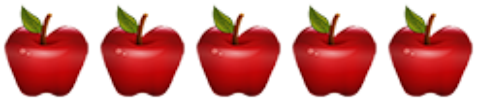

8 How many apples are there?

_____

Copyright © 2015 MathPlaza.com